Volume Song

<u>What is Volume?</u> (Timestamp 1:05)

- How much _____ a 3D shape takes up.
- Volume is measured with _____.

<u>Finding Volume</u>

- Find the area of the _____ and multiply by the _____.

<u>OR</u>

- Break the base down into _____ times _____.
  Then, multiply _____ times _____ times _____.

<u>Formulas for Volume</u>

- ____ = ____ x ____ x ____.
- ____ = _____ x ____.

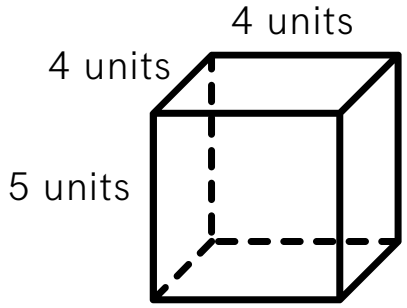

Ex. Find the volume.

The volume is _____ cubic units.

Practice 1

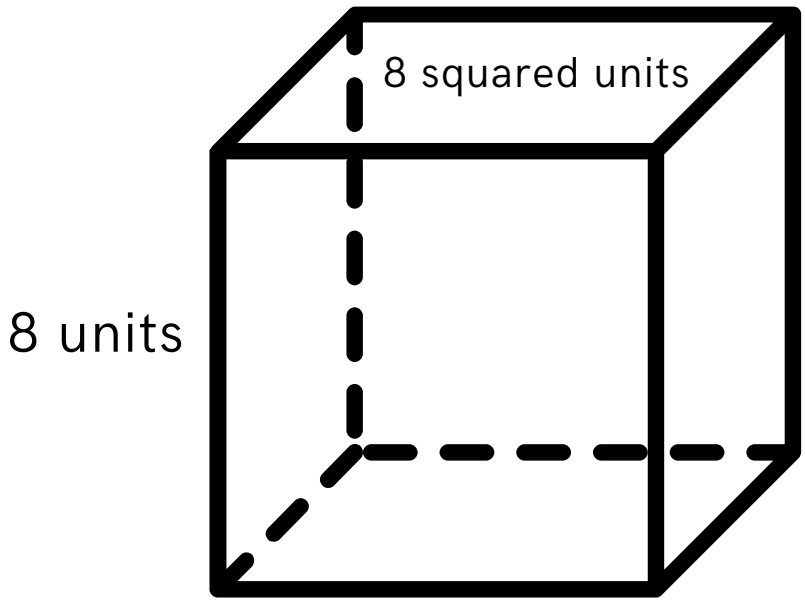

Find the volume.

The volume is _____ cubic units.

Practice 2

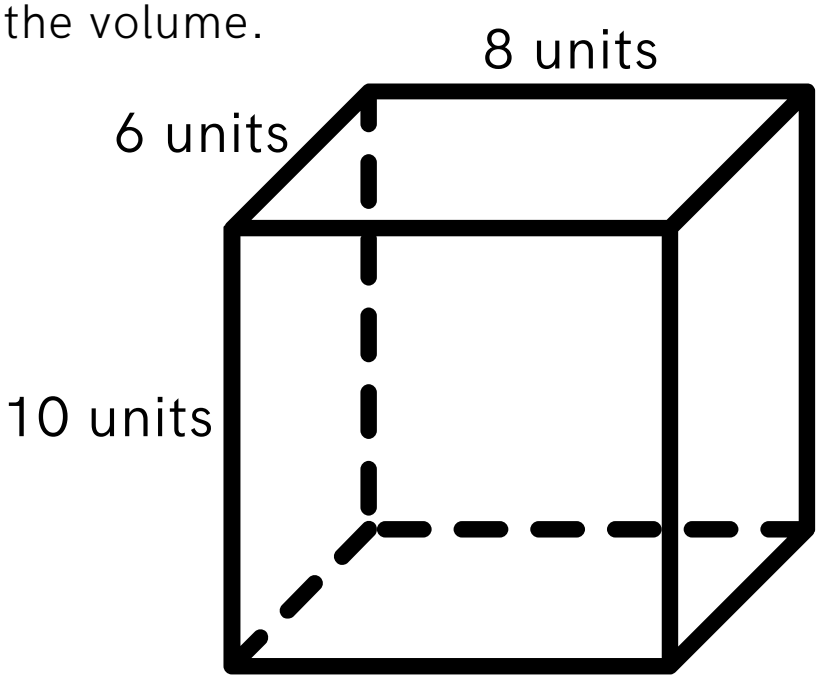

Find the volume.

The volume is _____ cubic units.